VIRGINIA STANDARDS OF LEARNING

Spring 2007 Released Test

END OF COURSE GEOMETRY

Form M0117, CORE 1

Property of the Virginia Department of Education

©2007 by the Commonwealth of Virginia, Department of Education, P.O. Box 2120, Richmond, Virginia 23218-2120. All rights reserved. Except as permitted by law, this material may not be reproduced or used in any form or by any means, electronic or mechanical, including photocopying or recording, or by any information storage or retrieval system, without written permission from the copyright owner. Commonwealth of Virginia public school educators may reproduce any portion of these released tests for non-commercial educational purposes without requesting permission. All others should direct their written requests to the Virginia Department of Education, Division of Student Assessment and School Improvement, at the above address or by e-mail to Student_Assessment@doe.virginia.gov.

Geometry Formula Sheet

Geometric Formulas

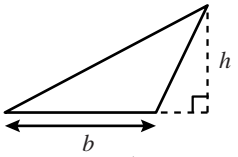

$A = \frac{1}{2}bh$

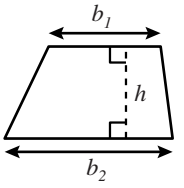

$A = \frac{1}{2}h(b_1 + b_2)$

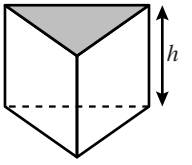

$V = Bh$
$L.A. = hp$
$S.A. = L.A. + 2B$

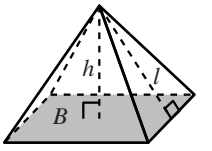

$V = \frac{1}{3}Bh$
$L.A. = \frac{1}{2}lp$
$S.A. = L.A. + B$

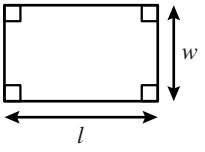

$A = lw$
$p = 2(l + w)$

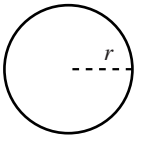

$A = \pi r^2$
$C = 2\pi r$

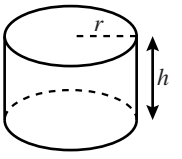

$V = \pi r^2 h$
$L.A. = 2\pi rh$
$S.A. = 2\pi r(h + r)$

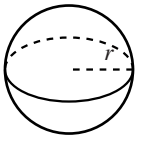

$V = \frac{4}{3}\pi r^3$
$S.A. = 4\pi r^2$

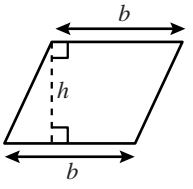

$A = bh$

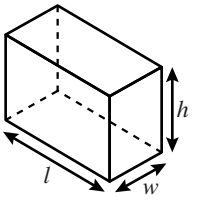

$V = lwh$
$S.A. = 2lw + 2lh + 2wh$

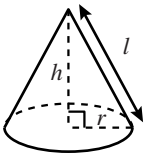

$V = \frac{1}{3}\pi r^2 h$
$L.A. = \pi rl$
$S.A. = \pi r(l + r)$

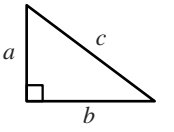

$c^2 = a^2 + b^2$

Geometric Symbols

Example	Meaning
$\angle A$	angle A
$m\angle A$	measure of angle A
$\overline{AB}$	line segment AB
AB	measure of line segment AB
$\overleftrightarrow{AB}$	line AB
$\triangle ABC$	triangle ABC
▭ $ABCD$	rectangle $ABCD$
▱ $ABCD$	parallelogram $ABCD$

Example	Meaning
$\overrightarrow{AB}$	vector AB
⌐	right angle
$\overleftrightarrow{AB} \parallel \overleftrightarrow{CD}$	Line AB is parallel to line CD.
$\overleftrightarrow{AB} \perp \overleftrightarrow{CD}$	Line AB is perpendicular to line CD.
$\angle A \cong \angle B$	Angle A is congruent to angle B.
$\triangle A \sim \triangle B$	Triangle A is similar to triangle B.
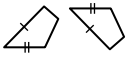	Similarly marked segments are congruent.
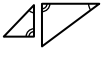	Similarly marked angles are congruent.

Abbreviations

Volume	V
Lateral Area	$L.A.$
Total Surface Area	$S.A.$
Area of Base	B

Pi

$\pi \approx 3.14$

$\pi \approx \frac{22}{7}$

Copyright © 2006 by the Commonwealth of Virginia Department of Education

Directions

Read each question carefully and choose the best answer. Then mark the space on your answer document for the answer you have chosen.

SAMPLE

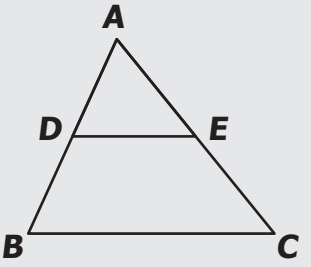

If $\triangle ABC$ is similar to $\triangle ADE$, then $AB : AD = ? : AE$. Which replaces the "?" to make the statement true?

A *AC*
B *AE*
C *DE*
D *BC*

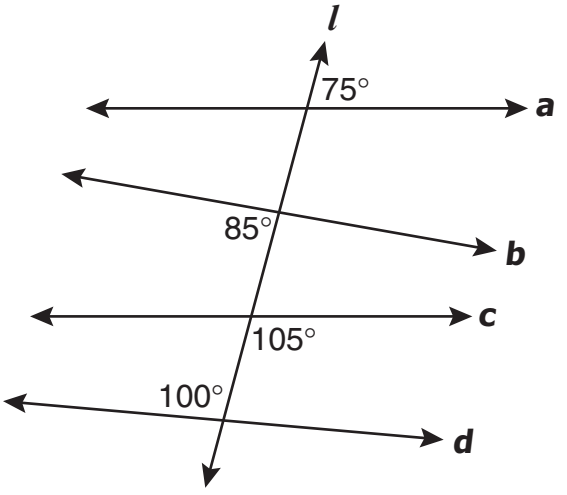

1 Transversal *l* cuts lines *a*, *b*, *c*, and *d*.

Which two lines are parallel?

A *a* and *c*
B *a* and *d*
C *b* and *c*
D *b* and *d*

GO ON

2

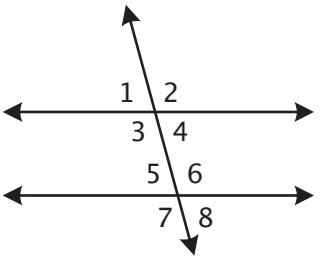

In the figure above, ∠2 and ∠6 are a pair of —

F consecutive interior angles

G alternate interior angles

H vertical angles

J corresponding angles

3 One exterior angle of a regular polygon measures 72°. What is the measure of one interior angle?

A 18°

B 108°

C 360°

D 540°

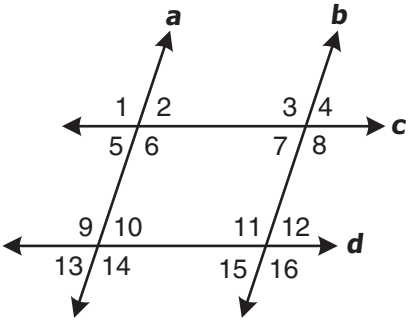

4 In this drawing, $a \parallel b$ and $c \parallel d$.

Which angle is *not* necessarily congruent to $\angle 1$?

F $\angle 3$

G $\angle 9$

H $\angle 12$

J $\angle 16$

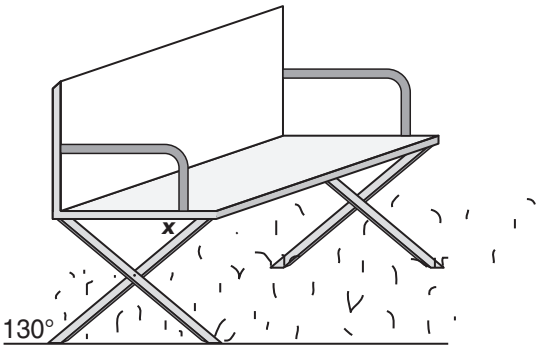

5 The support legs on a bench are attached in such a way that the angle made by one leg with the ground is 130°.

What must the measure of the angle marked *x* be in order for the seat of the bench to be parallel to the ground?

A 50°

B 65°

C 90°

D 130°

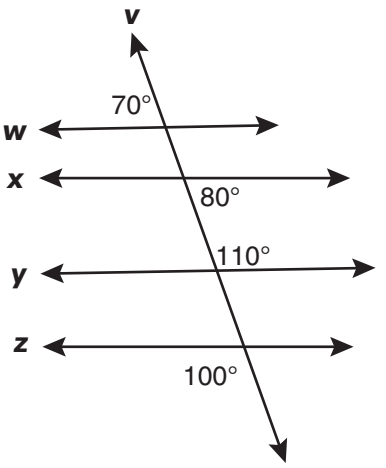

6 Line *v* is a transversal.

Which is a true statement?

F $w \parallel y$ and $x \parallel z$

G $w \parallel x$ and $y \parallel z$

H $w \parallel z$ and $x \parallel y$

J $w \parallel x$ and $x \parallel y$

7

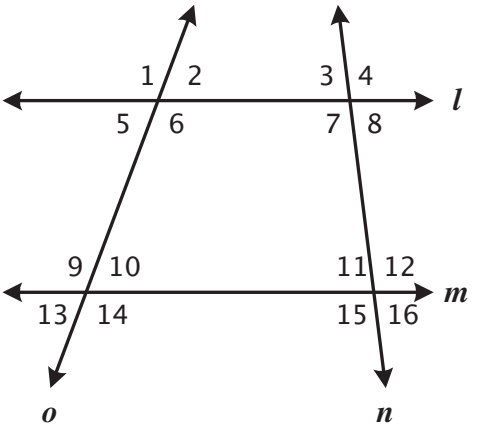

In the drawing above, $\angle 4$ and $\angle 12$ are —

A alternate interior angles
B consecutive interior angles
C corresponding angles
D a linear pair

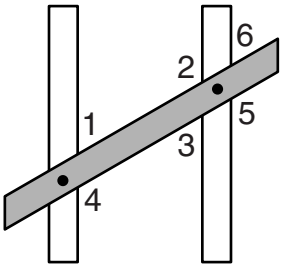

8 A carpenter nailed a board across two beams, forming the angles shown.

Which equal measures would ensure the beams are parallel?

F $m\angle 1 = m\angle 2$
G $m\angle 1 = m\angle 3$
H $m\angle 2 = m\angle 5$
J $m\angle 3 = m\angle 4$

9

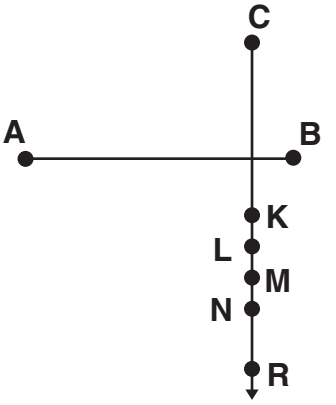

Which segment is congruent to $\overline{AB}$?

A $\overline{CK}$

B $\overline{CL}$

C $\overline{CM}$

D $\overline{CN}$

GO ON

10

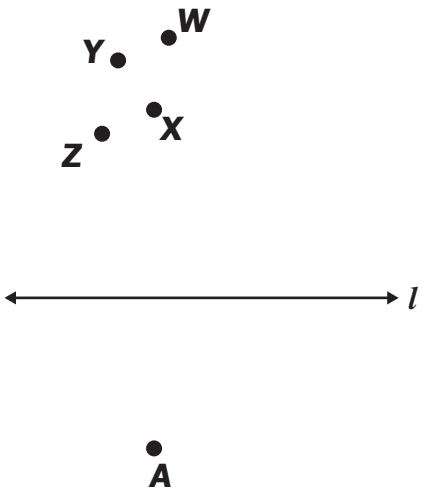

Which point apparently lies on the perpendicular to l from A?

F X
G Y
H Z
J W

GO ON

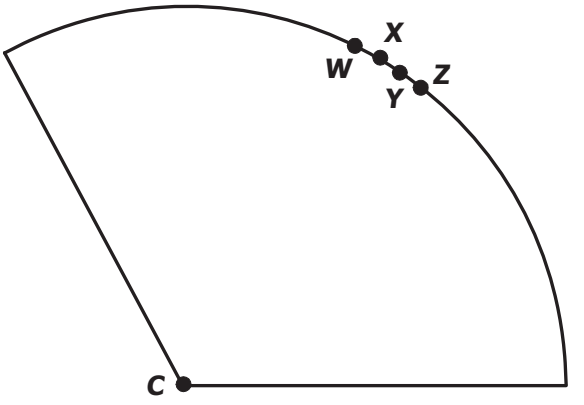

11 One piece of pie is left for two boys to share.

Where should the pie be cut to ensure each gets an equal piece?

A $\overline{CZ}$

B $\overline{CY}$

C $\overline{CX}$

D $\overline{CW}$

12 **If $p \rightarrow q$, and $q \rightarrow r$, then —**

F $r \rightarrow p$

G $p \rightarrow r$

H $\sim r \rightarrow p$

J $r \rightarrow \sim p$

13 **If the conditional statement**

"If you have a laptop, then you have a computer"

is represented by $p \rightarrow q$, what is the symbolic representation of

"If you have a computer, then you do not have a laptop"?

A $q \rightarrow \sim p$

B $\sim q \rightarrow p$

C $p \rightarrow \sim q$

D $\sim q \rightarrow \sim p$

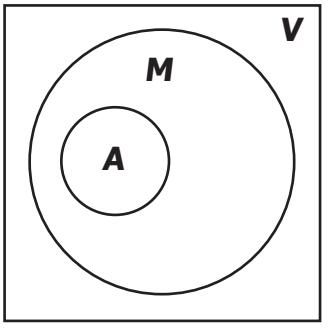

14 In the Venn diagram below, *V* represents the set of all vehicles, *M* represents the set of all motorized vehicles, and *A* represents the set of all automobiles.

Based on the diagram, which is a valid conclusion?

F All automobiles are motorized vehicles.

G All motorized vehicles are automobiles.

H Some automobiles are not motorized vehicles.

J No automobiles are motorized vehicles.

15 Which triangle below is *not* congruent to the other three triangles?

A

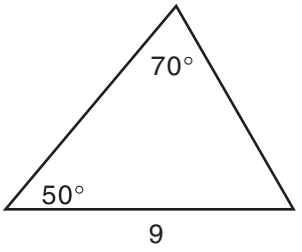

B

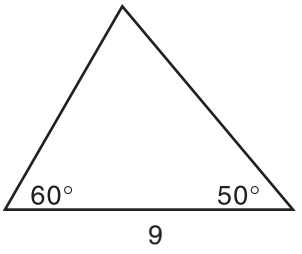

C

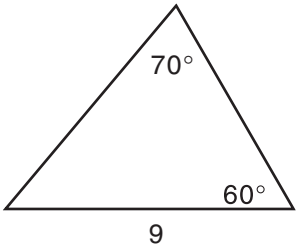

D

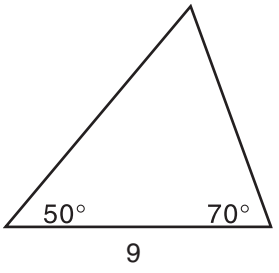

16

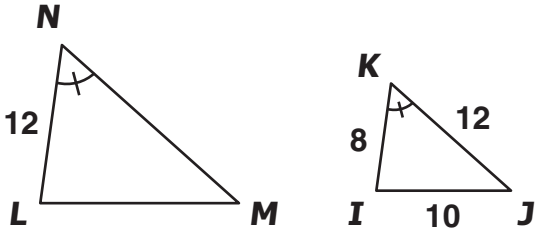

Which additional piece of information would prove that $\triangle IJK \sim \triangle LMN$?

F $NM = 18$

G $LM = 18$

H $NM = 15$

J $LM = 10$

GO ON

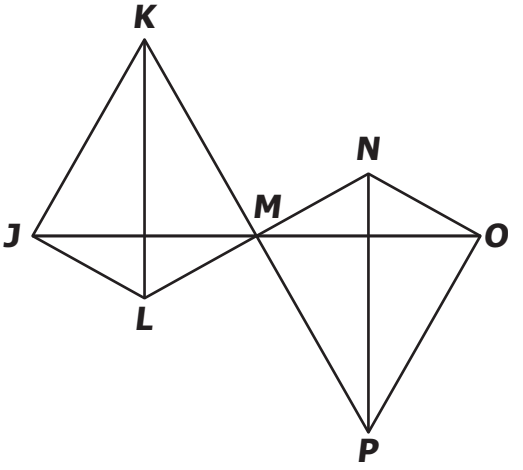

17 Given: *M* is the midpoint of $\overline{LN}$ and $\overline{KP}$.

The given information is sufficient to prove $\triangle KML \cong \triangle PMN$ by which postulate/theorem?

A Angle-Side-Angle
B Side-Side-Side
C Side-Angle-Side
D Angle-Angle-Side

18 Which of the following could *not* be the lengths of the sides of a triangle?

F 6 ft, 3 ft, 9 ft
G 3 cm, 4 cm, 5 cm
H 4 in., 6 in., 8 in.
J 5 km, 2 km, 4 km

19 **In $\triangle DEF$, $m\overline{DE} = 8$ inches, $m\overline{EF} = 6$ inches, and $m\overline{DF} = 10$ inches. Which lists the angles in order from *smallest* to *largest*?**

A $\angle D, \angle E, \angle F$

B $\angle F, \angle D, \angle E$

C $\angle E, \angle F, \angle D$

D $\angle D, \angle F, \angle E$

20 **In $\triangle ABC$, if $m\angle C < m\angle B < m\angle A$, then —**

F $AB < AC < BC$

G $AC < AB < BC$

H $AB < BC < CA$

J $BC < AB < CA$

21

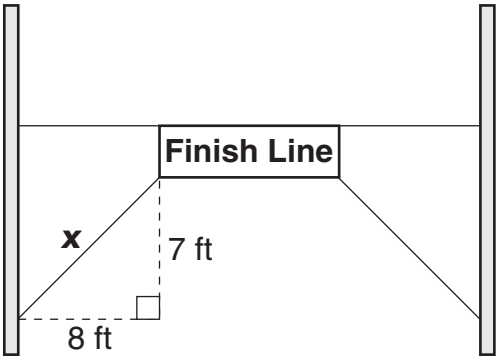

To mark the end of a race, a finish-line banner is stretched across the road as shown in the drawing.

Which is closest to the length of the support rope designated by *x* in the drawing?

A 9.5 ft

B 10.6 ft

C 12.0 ft

D 15.0 ft

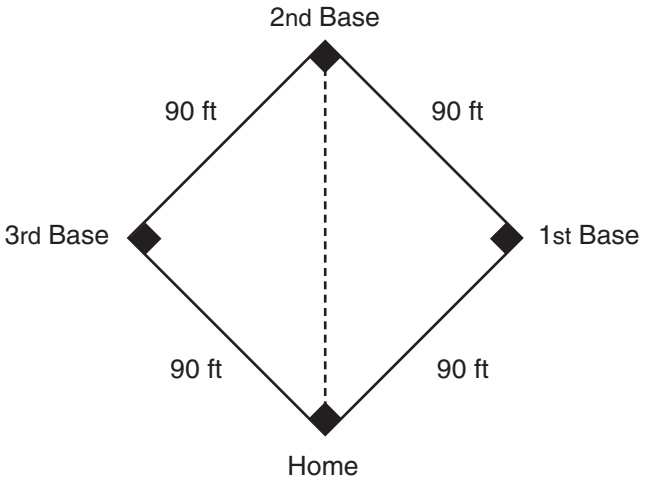

22 A baseball diamond is in the shape of a square, 90 feet on a side.

What is the direct distance from home plate to second base?

F 90 ft

G $90\sqrt{2}$ ft

H $90\sqrt{3}$ ft

J 180 ft

GO ON

23

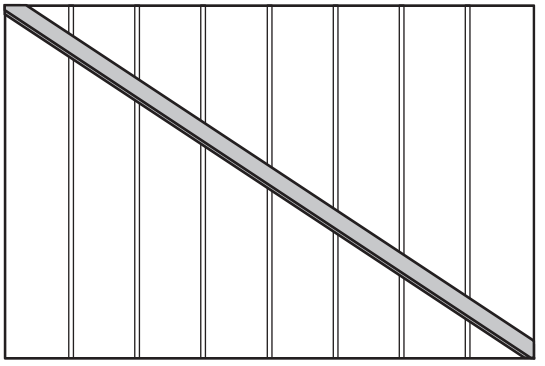

What is the length of a diagonal brace that could be used for a wall 9 feet high and 12 feet long?

A 12 ft

B 13 ft

C 14 ft

D 15 ft

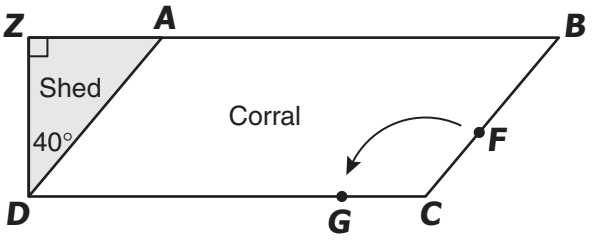

24 Gene's horse corral, labeled *ABCD* in the drawing, is shaped as a parallelogram and is adjacent to the shed, labeled *ZAD*.

If a gate, labeled *CF*, opens all the way to the corral fence, position labeled *CG*, through how many degrees does the gate swing?

F 40°
G 50°
H 130°
J 140°

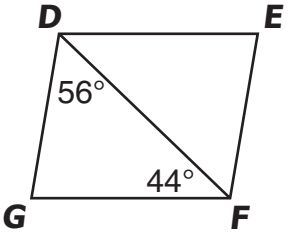

25 A diagonal of parallelogram *DEFG* forms angles with measures as shown.

What is the measure of $\angle DEF$?

A 44°
B 56°
C 80°
D 100°

GO ON

26

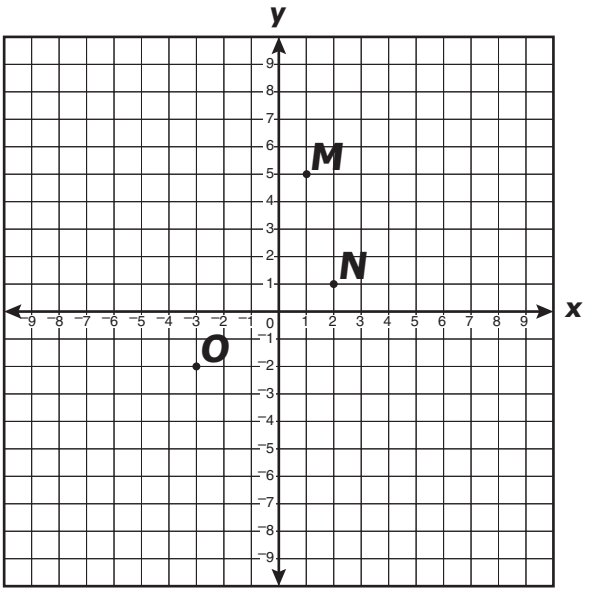

Quadrilateral *MNOP* is a parallelogram. The coordinates of three of its vertices are $M(1,5)$, $N(2,1)$, and $O(^-3,^-2)$. If $(x,2)$ are the coordinates of *P*, what is the value of *x* ?

F $^-5$

G $^-4$

H $^-3$

J 0

GO ON

27

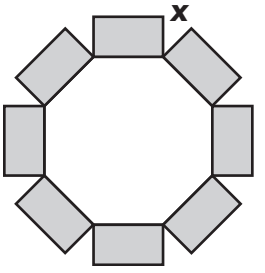

Rectangular flowerbeds are built on each side of a fishpond in the shape of a regular octagon.

What is the measure of the angle, *x*, between two consecutive flowerbeds?

A 30°

B 45°

C 60°

D 90°

28

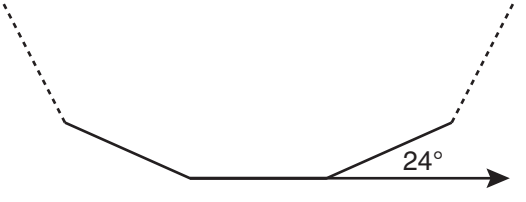

A portion of a regular polygon is shown. The polygon has —

F 15 sides

G 16 sides

H 18 sides

J 20 sides

29 Each interior angle of a regular polygon has a measure of 162°. The polygon has a total of —

A 17 sides
B 18 sides
C 19 sides
D 20 sides

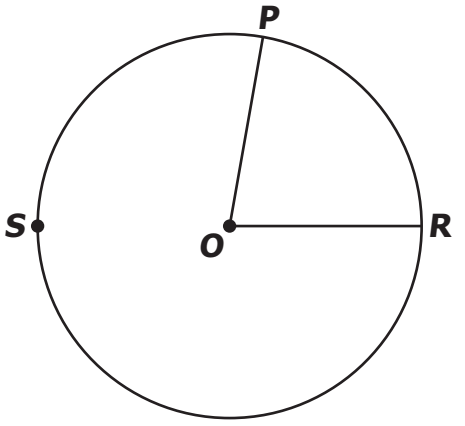

30 In circle *O*, the degree measure of $\overset{\frown}{PSR}$ is 280°.

What is the degree measure of $\angle POR$?

F 160°
G 85°
H 80°
J 40°

GO ON

31

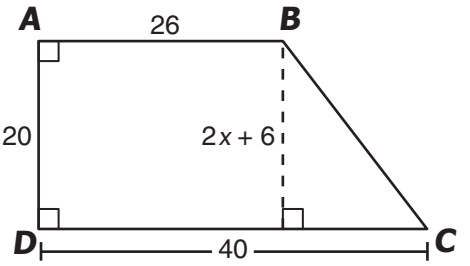

What is the value of *x* in trapezoid *ABCD* ?

A 17
B 13
C 10
D 7

GO ON

32

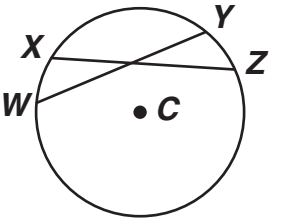

In circle C, m $\widehat{WX} = 25°$, m $\widehat{XY} = 40°$, m $\widehat{YZ} = 25°$, and $WY = 24$ centimeters.

What is the length of $\overline{XZ}$?

F 12 cm
G 24 cm
H 25 cm
J 65 cm

33 **A pizza has a diameter of 16 inches. Which is closest to the area of one slice if the pizza is divided into 6 equal pieces?**

A 134.1 sq in.
B 117.1 sq in.
C 67.2 sq in.
D 33.5 sq in.

34

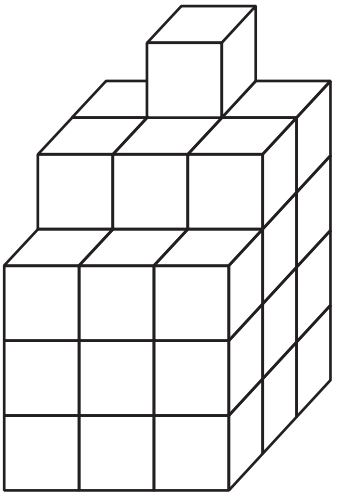

Assuming the solid is constructed from cubes measuring 1 unit on each edge and that the figure is completely solid, what is the volume of the cubic solid shown above?

F 12 cubic units

G 34 cubic units

H 59 cubic units

J 68 cubic units

35

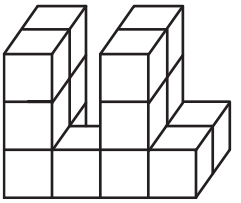

Which could *not* be a two-dimensional view of the block of cubes shown above?

A

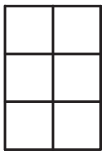

B

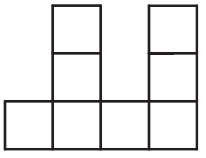

C

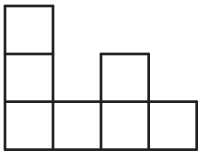

D

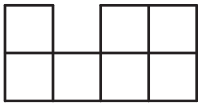

36 Which is closest to the volume of a sphere with a radius equal to 8 centimeters?

F 267.9 cm^3

G 803.8 cm^3

H 1,607.7 cm^3

J 2,143.6 cm^3

37 What is the total surface area of a rectangular prism box that measures 5 feet by 1 foot by 1 foot?

A 5 sq ft
B 20 sq ft
C 22 sq ft
D 30 sq ft

38

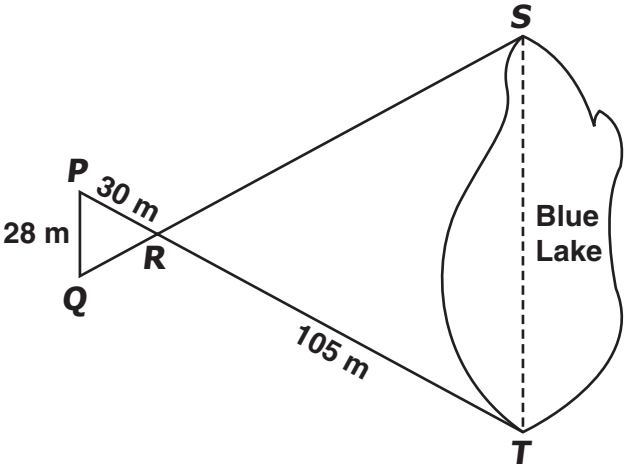

If $\overleftrightarrow{PQ}$ is parallel to $\overleftrightarrow{ST}$, what is *ST*, the width of the lake?

F 62 meters
G 70 meters
H 84 meters
J 98 meters

GO ON

39

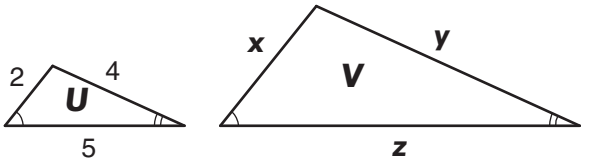

The ratio of the perimeter of $\triangle U$ to the perimeter of $\triangle V$ is 1 : 2.

If the triangles are similar, what is the value of $x + y$?

A 3
B 6
C 12
D 18

GO ON

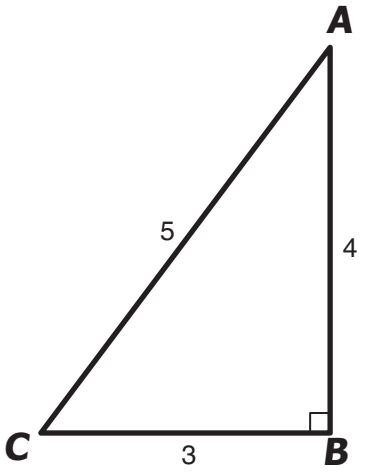

40 Right triangle *ABC* has the measures shown.

What is the *maximum* number of different lines of symmetry that can be drawn through △*ABC*?

F 0

G 1

H 2

J 3

41

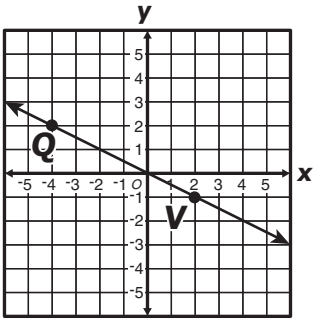

What is the apparent slope of $\overleftrightarrow{QV}$?

A -2

B $-\frac{1}{2}$

C $\frac{1}{2}$

D 2

GO ON

42

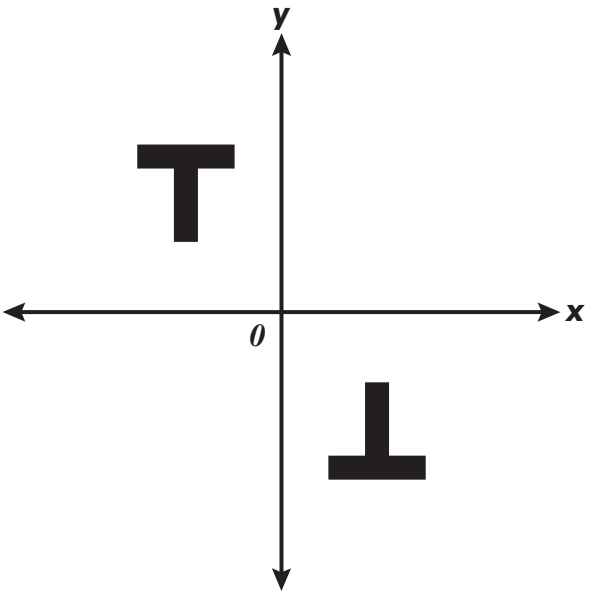

In relation to one figure, the other figure is apparently a —

F reflection across the line $y = 1$

G reflection across the line $y = x$

H 90° rotation about the origin

J 180° rotation about the origin

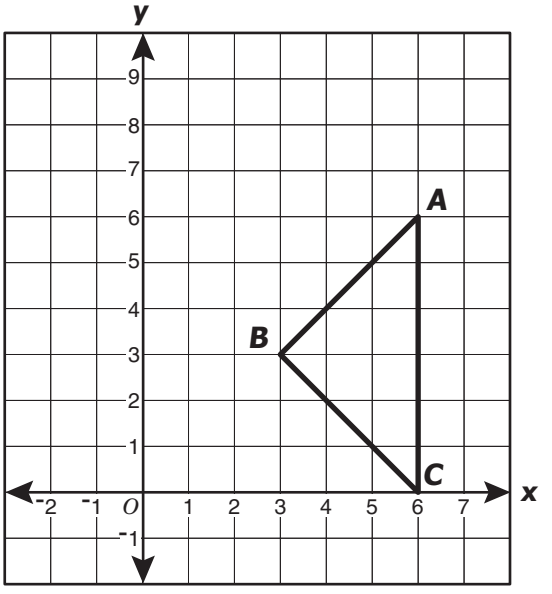

43 Triangle *ABC* is placed on a grid as shown.

The apparent midpoint of $\overline{AB}$ is —

A $(1.5, 1.5)$

B $(3, 3)$

C $(4.5, 4.5)$

D $(4.5, 1.5)$

GO ON

44

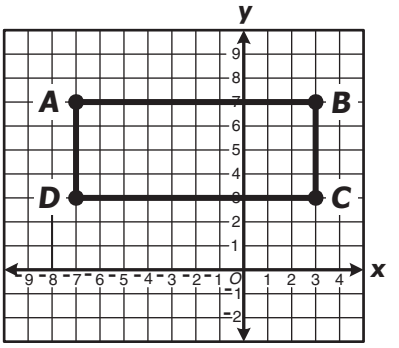

Rectangle *ABCD* is placed in a coordinate plane as shown.

Which equation describes a line of symmetry for rectangle *ABCD*?

F $x = 2$

G $x = 5$

H $y = 5$

J $y = x$

GO ON

45

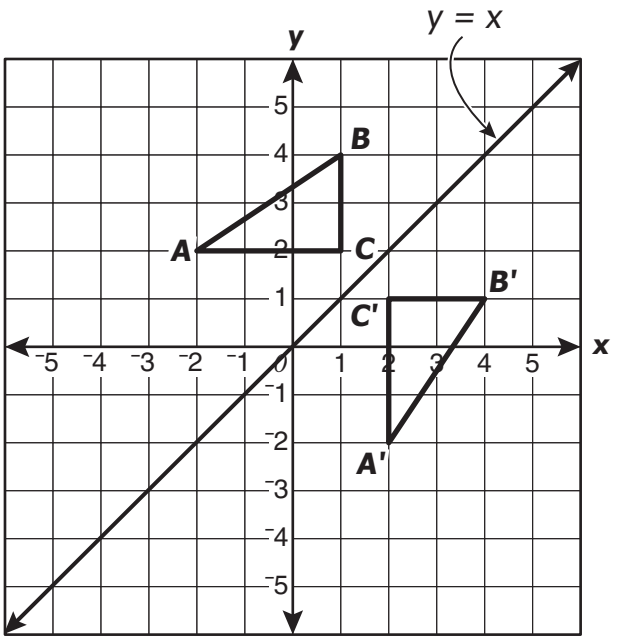

$\triangle A'B'C'$ is apparently the result of —

A reflecting $\triangle ABC$ across the y-axis

B reflecting $\triangle ABC$ across the x-axis

C rotating $\triangle ABC$ about the point (1, 2)

D reflecting $\triangle ABC$ across the line $y = x$

Answer Key-EOC021-M0117

Test Sequence Number	Correct Answer	Reporting Category	Reporting Category Description
1	A	001	Lines and Angles
2	J	001	Lines and Angles
3	B	001	Lines and Angles
4	H	001	Lines and Angles
5	A	001	Lines and Angles
6	F	001	Lines and Angles
7	C	001	Lines and Angles
8	G	001	Lines and Angles
9	D	001	Lines and Angles
10	F	001	Lines and Angles
11	C	001	Lines and Angles
12	G	002	Triangles and Logic
13	A	002	Triangles and Logic
14	F	002	Triangles and Logic
15	D	002	Triangles and Logic
16	F	002	Triangles and Logic
17	C	002	Triangles and Logic
18	F	002	Triangles and Logic
19	D	002	Triangles and Logic
20	F	002	Triangles and Logic
21	B	002	Triangles and Logic
22	G	002	Triangles and Logic
23	D	002	Triangles and Logic
24	H	003	Polygons and Circles
25	C	003	Polygons and Circles
26	G	003	Polygons and Circles
27	B	003	Polygons and Circles
28	F	003	Polygons and Circles
29	D	003	Polygons and Circles
30	H	003	Polygons and Circles
31	D	003	Polygons and Circles
32	G	003	Polygons and Circles
33	D	003	Polygons and Circles
34	G	004	Three-Dimensional Figures
35	C	004	Three-Dimensional Figures
36	J	004	Three-Dimensional Figures
37	C	004	Three-Dimensional Figures
38	J	004	Three-Dimensional Figures
39	C	004	Three-Dimensional Figures
40	F	005	Coordinate Relations and Transformations
41	B	005	Coordinate Relations and Transformations
42	J	005	Coordinate Relations and Transformations
43	C	005	Coordinate Relations and Transformations
44	H	005	Coordinate Relations and Transformations
45	D	005	Coordinate Relations and Transformations

Geometry, Core 1

If you get this many items correct:		Then your converted scale score is:
0		000
1		182
2		217
3		238
4		254
5		266
6		277
7		286
8		294
9		302
10		309
11		315
12		321
13		327
14		332
15		338
16		343
17		348
18		353
19		358
20		363
21		368
22		372
23		377
24		382
25		387
26		391
27		396
28		**401**
29		406
30		411
31		417
32		422
33		428
34		434
35		441
36		448
37		455
38		464
39		473
40		483
41		496
42		**512**
43		533
44		568
45		600